Name

PENNY

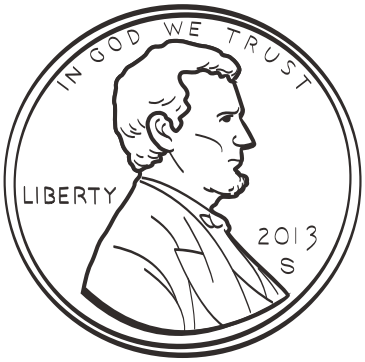

There are one hundred pennies in one dollar.

Penny
1 cent

Penny

Penny

A penny
is 1 cent.

Name

NICKEL

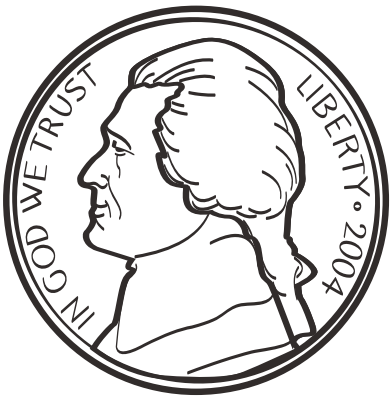

There are twenty nickels in one dollar.

Nickel

5 cents

nickel

nickel

A nickel

is 5 cents.

Name

DIME

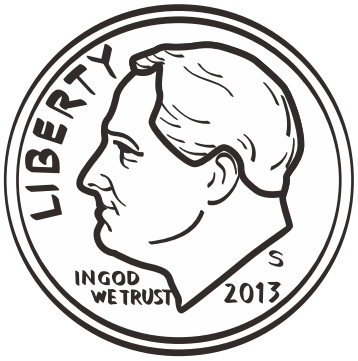

There are ten dimes in one dollar.

Dime
10 cents

dime dime

dime dime

A dime

is 10 cents.

Name

QUARTER

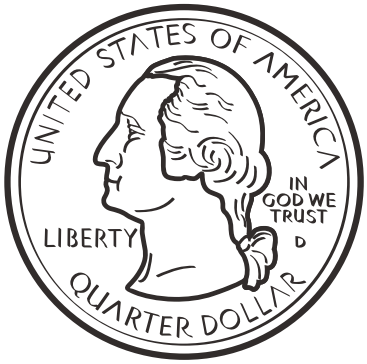

There are four quarters in one dollar.

Quarter

25 cents

quarter

quarter

A quarter

is 25 cents.

Name:

Money Words

Write the money words in ABC order.

quarter

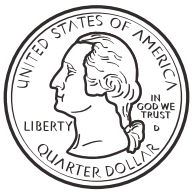

1.

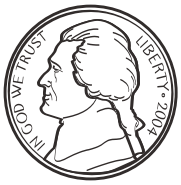

nickel

2.

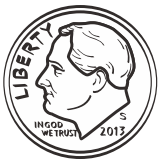

dime

3.

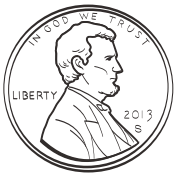

penny

4.

dollar

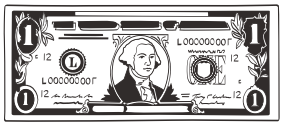

5.

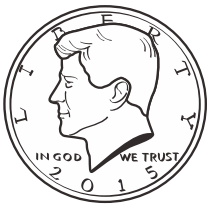

half dollar

6.

Name

COLOR THE COINS

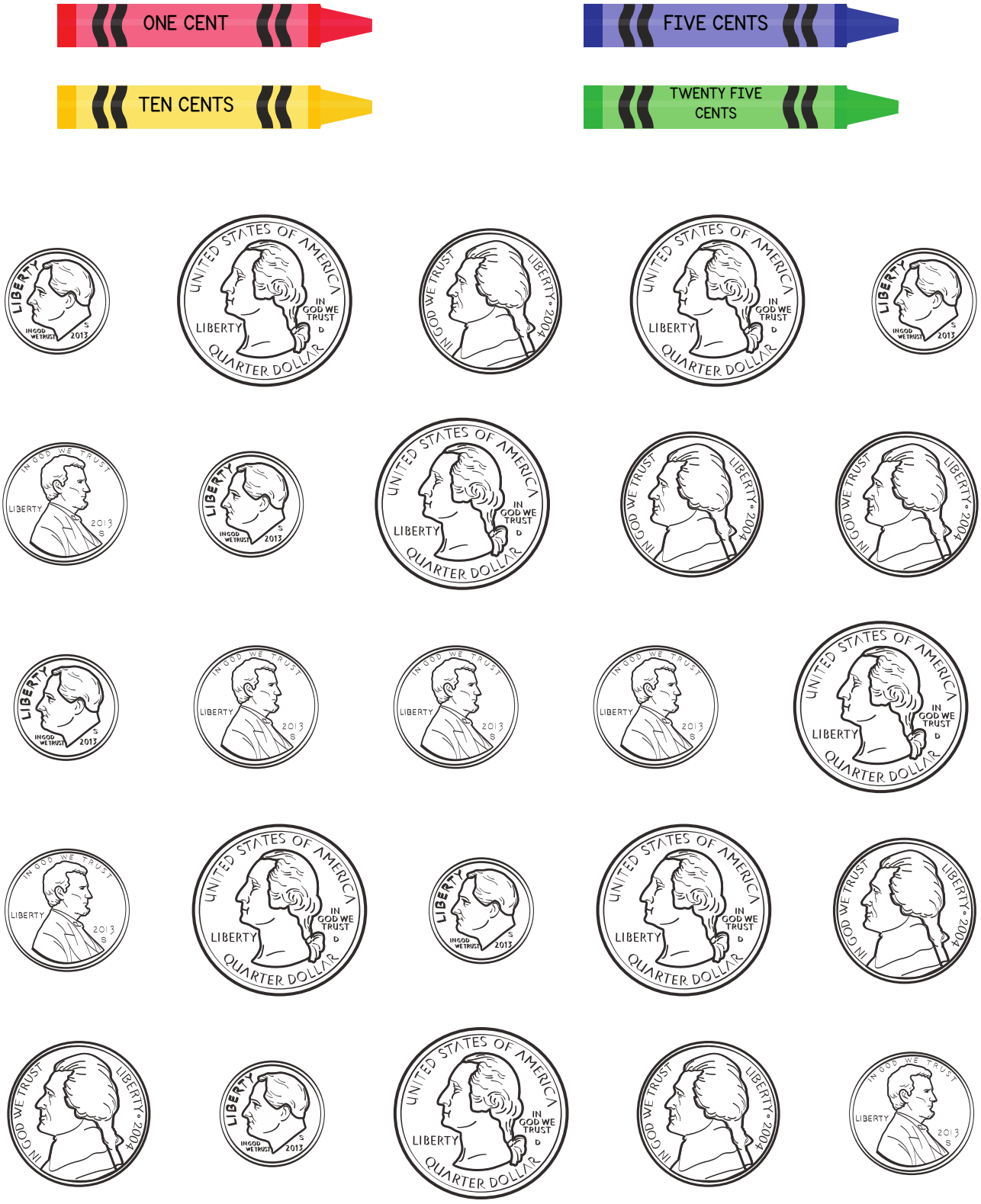

Color the coins below using the colors provided in the key.

Name: Date:

American Money– Coins

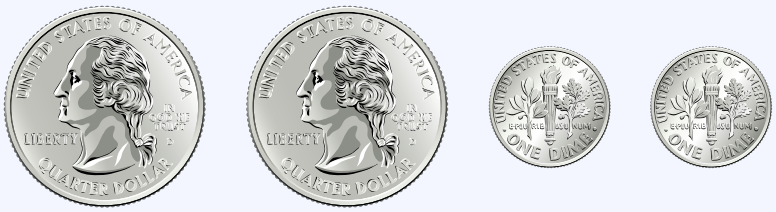

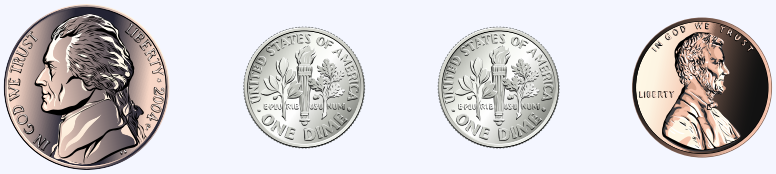

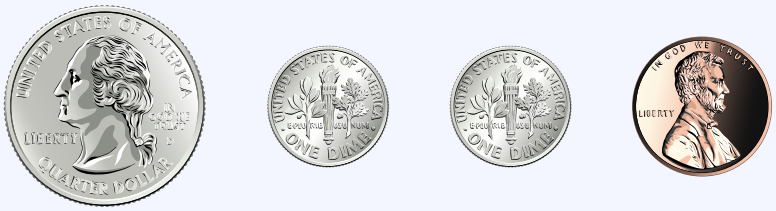

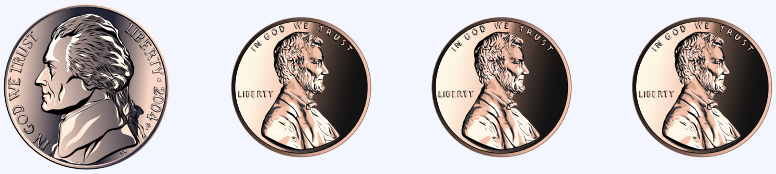

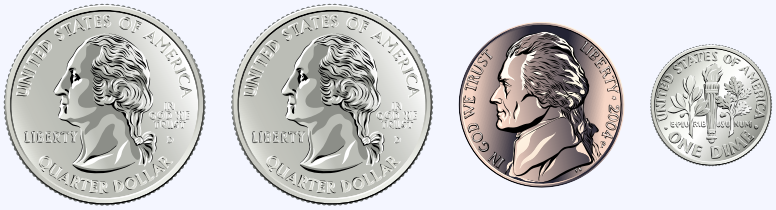

Write the correct total next to each set of coins.

$0.26 $0.08 $0.70 $0.46 $0.65

Name _____ Date _____

Coin Review

1. Write the name and value of the following coins

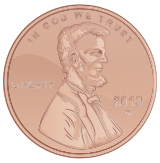

_____ _____

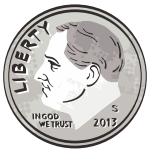

_____ _____

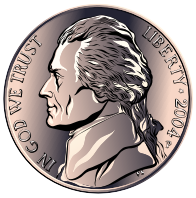

_____ _____

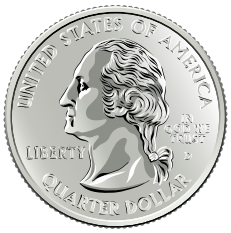

_____ _____

2. Write the value for each group of coins.

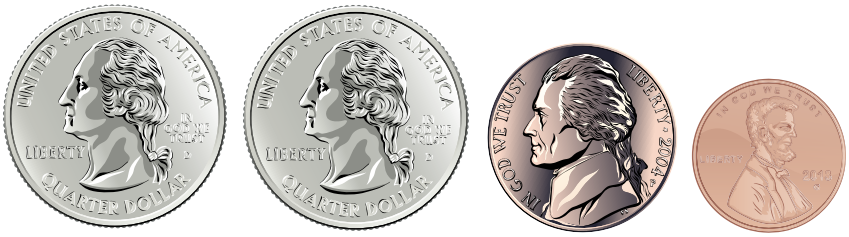

_____

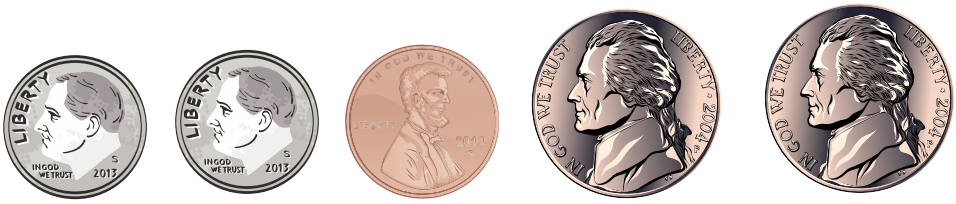

_____

3. Show two different ways to make 38¢

4. Sean buys a bunch of bananas for 3 quarters, 2 dimes, and 4 pennies. How much did he pay for the bananas?

_____

5. Naomi buys an ice cream cone for 2 quarters, 3 dimes, and 1 nickel. How much did she pay for the ice cream cone?

_____

6. Tom has 4 quarters in his piggy bank. His mom gives him 3 dimes and 2 nickels to put in his piggy bank. How much money does he have in all?

_____

7. Michael has 3 quarters. He buys a juicebox for 60¢. How much change should he get?

_____

Name:

MONEY MATCH

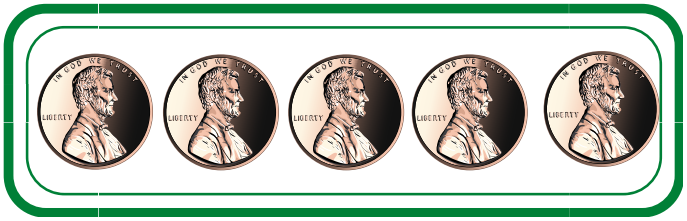

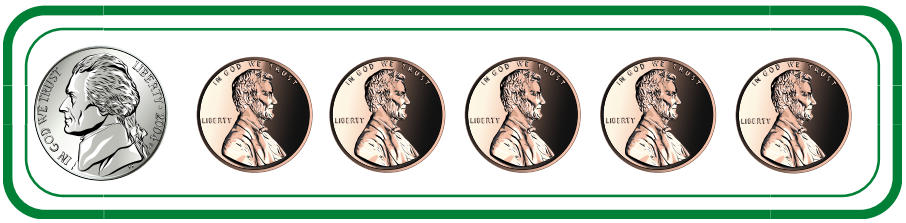

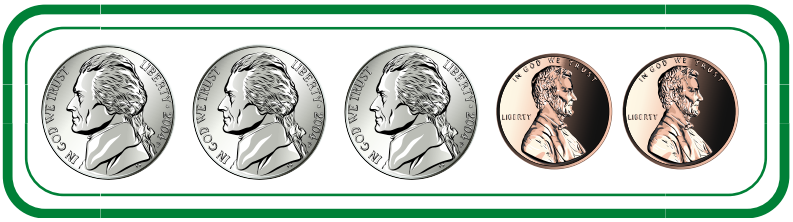

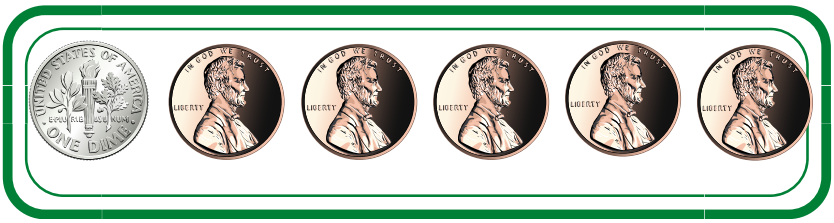

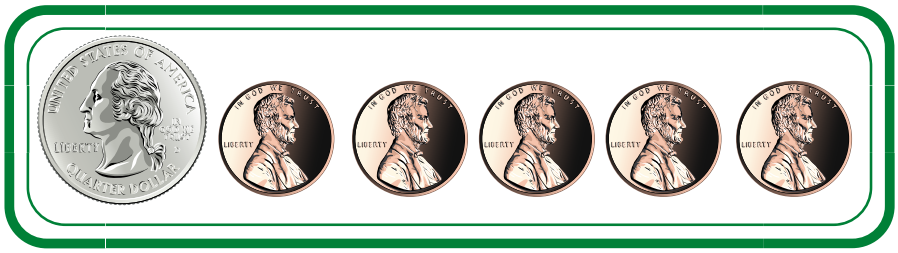

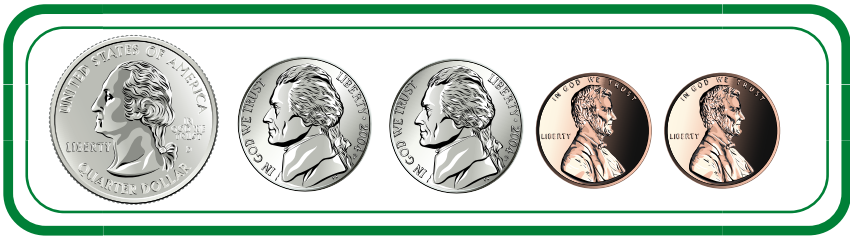

Match each amount of coins with the correct amount of money.

- 30¢
- 37¢
- 5¢
- 10¢
- 17¢
- 15¢

Name _____ Date _____

Marketplace Math

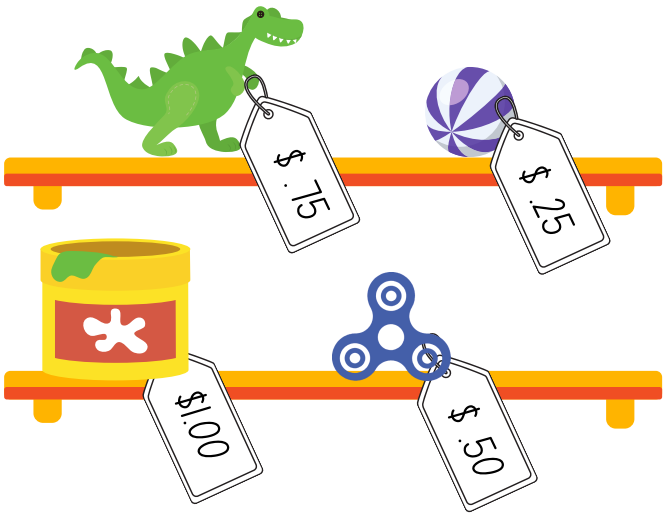

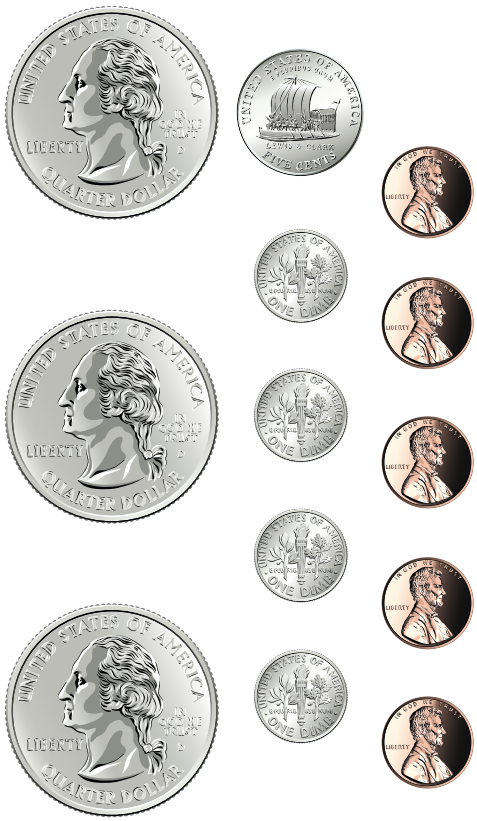

You go to the store and use your coins to buy a toy.
You have been saving your money and have $1.25.

1. Use the workspace to circle the coins you need.
2. Add up the coin amount in the space to make sure you have enough money.
3. Circle the toy you bought.

Show your work!